Name .....

26:3 C

# Percentages of shapes

1. Write the shaded percentage of each hundred square.

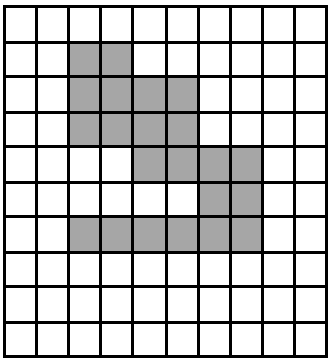

_____ %

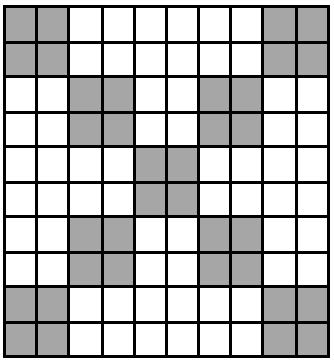

_____ %

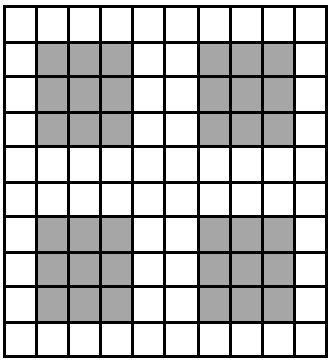

_____ %

2. Write the shaded parts as a percentage and a fraction.

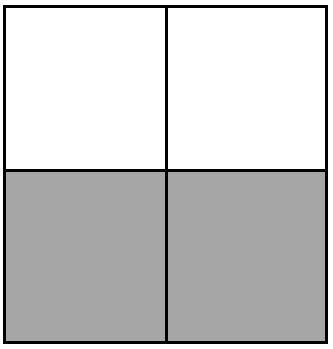

50% or $\frac{1}{2}$

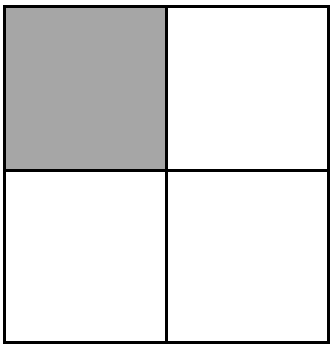

% or

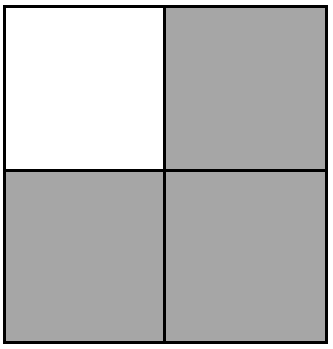

% or

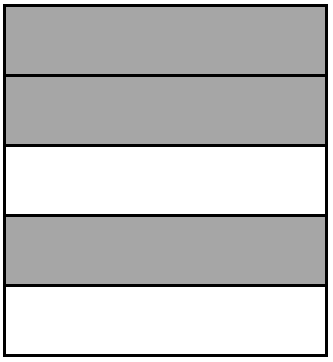

% or

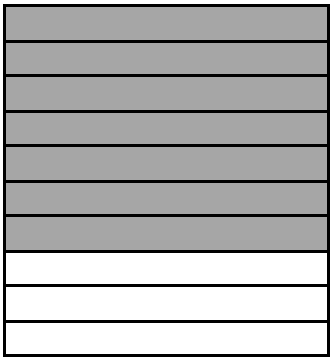

% or

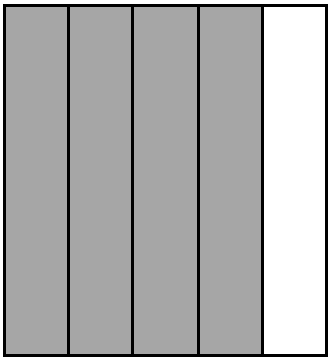

% or